Dt. 25.05.21

EXERCISE 3.2

Do in book & copy.

Colour it if you get all your sums right.

A. Solve the following.

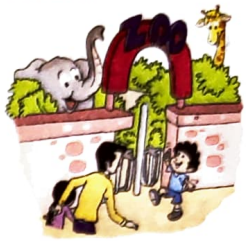

The entry ticket to the zoo costs ₹ 15. The entry ticket for a magic show costs ₹ 82. Which costs less – the ticket to the zoo or the ticket for the magic show? How much less does it cost?

7	12	
8	2	cost of ticket for the magic show
− 1	5	cost of ticket for the zoo
6	7	

The ticket for the zoo costs ₹ 67 less.

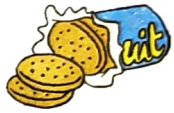

Sid baked 12 cookies on Sunday and 14 cookies on Monday. How many more cookies did he bake on Monday?

1	4	cookies baked on Monday.
− 1	2	cookies baked on Sunday.
0	2	

Sid baked 2 more cookies on Monday.

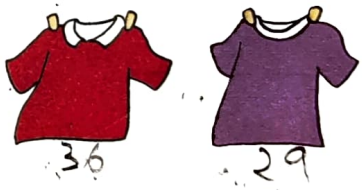

In Ravi Uncle's shop, there are 36 red T-shirts and 29 purple T-shirts. Which colour T-shirts are more – red or purple? How many more?

2	16	
~~3~~	~~6~~	Red T-shirts
− 2	9	Purple T-shirts
0	7	

Red T-shirts are 7 more than Purple T-shirts.

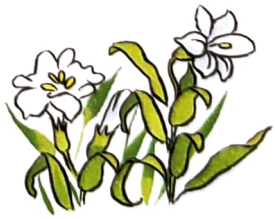

There are 30 lilies in a flower vase. 24 lilies are white. How many lilies are not white?

2	10	
~~3~~	~~0~~	Lilies
− 2	4	white lilies
0	6	

6 lilies are not white.

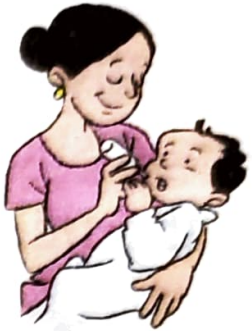

66 babies were brought for polio drops to a hospital. 29 babies have been given the drops. How many babies are yet to get the drops?

5	16	babies brought for polio drops
~~6~~	~~6~~	
− 2	9	given polio drops
3	7	

37 babies are yet to get the polio drops.

HOTS questions

Subtract across and down to find the magic number.

(–) →

(–) ↓

7	– 6	= 1
– 5	– 4	= 1
= 2	= 2	= 0

(–) →

(–) ↓

8	– 5	= 3
– 3	– 2	= 1
= 5	= 3	= 2

(–) →

(–) ↓

9	– 2	= 7
7	– 1	= 6
2	– 1	= 1

Subtract me from 8. You still have 8. Which number am I? (8 – 8 = 0)

check it

8 – 0 = 8