ROLL OR SLIDE?

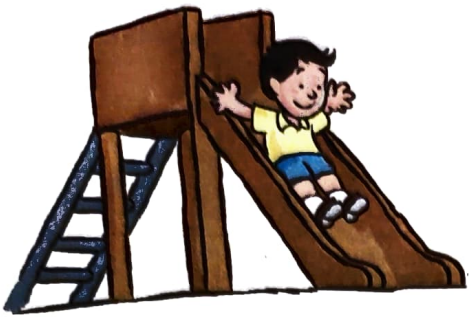

Bijoy is sliding.

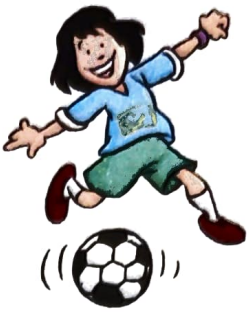

The football is rolling.

LEARNING BY DOING

ENRICHMENT ACTIVITY

Do in book.

- Take a . Push it. Does it roll or does it slide? roll
- Take a . Push it. Does it roll or does it slide? slides
- Take a . Push it. Does it roll or does it slide? Or, does it both roll and slide? it both roll and slide

ENRICHMENT ACTIVITY

CHECKPOINT!

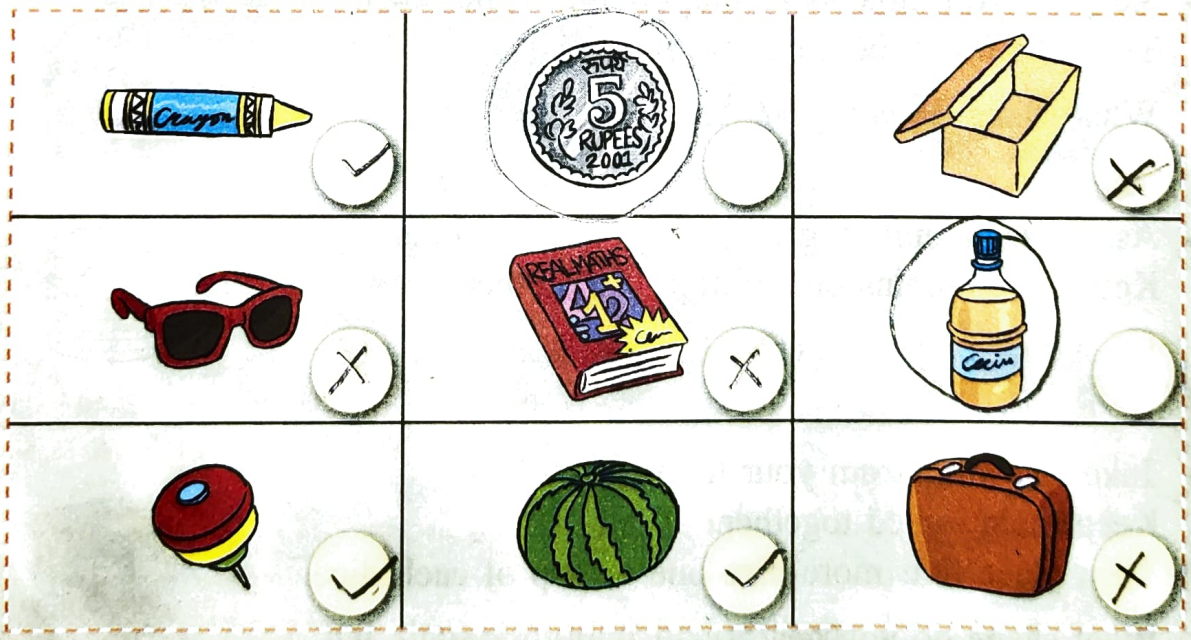

Now try rolling or sliding the following objects. Tick (✔) the objects that roll. Put a cross (✗) against the objects that slide. Circle the ones that can both roll and slide.

STRAIGHT AND CURVED LINES

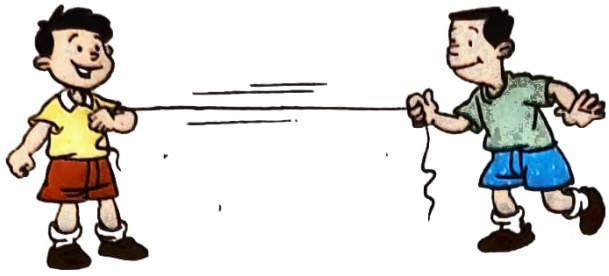

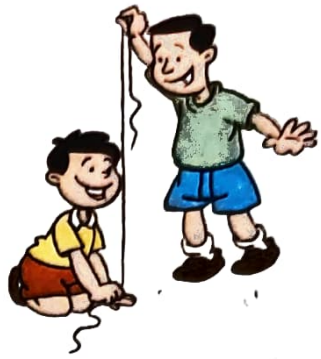

Hold a ribbon tightly. In both these cases, you get a straight line.

Now, hold the ribbon loosely.

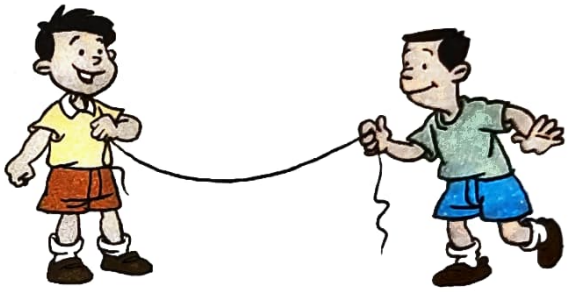

You get a curved line.

Straight lines are of 3 kinds.

STANDING LINE

SLEEPING LINE

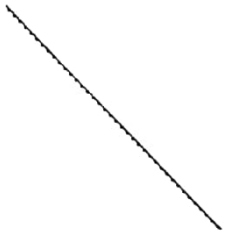

SLANTING LINE

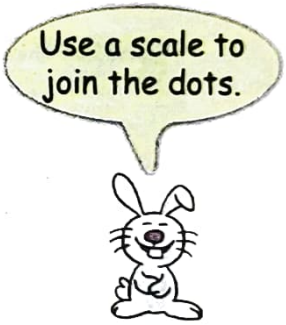

LEARNING BY DOING

ENRICHMENT ACTIVITY

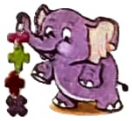

Take some matchsticks. Use them to write today's date.

glue

Project

14-11-2017

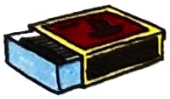

How many lines of each kind did you make?

16-11-2021

EXERCISE 11.1

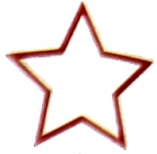

Colour it if you get all your sums right

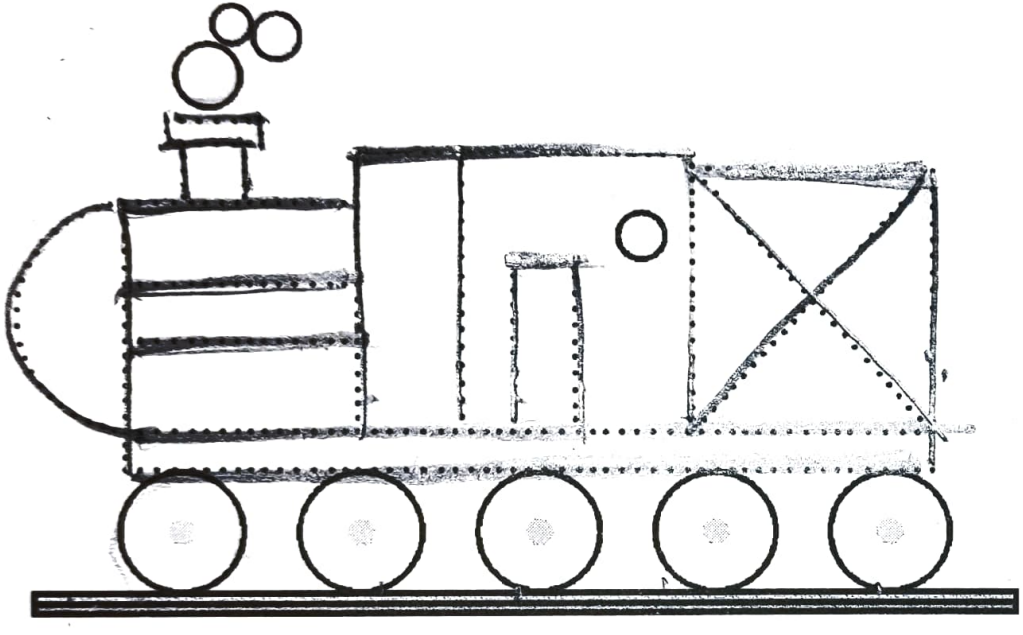

A. Join the dots and colour the picture. How many lines of each kind did you draw?

Do in book.

Standing lines	9
Sleeping lines	10
Slanting lines	2
Curved lines	1

Extra Questions

Dt. 16.11.21 (class - II)

(1) fill in the blanks. (Do in your copy)

a) A triangle has [3] corners.

b) [Brick] is an example of cuboid.

c) [Circle] has no sides.

d) Ice-cube is an example of [Cube]

e) A square has 4 [equal] sides

(f) A rectangle has [4] sides and [4] corners.

g) Football is an example of [Sphere]

h) [Funnel] is an example of cone

i) [Chalk] is an example of Cylinder.

j) Triangle is a [Plane] shape.

k) Cuboid is a [Solid] shape.

l) Does a ball roll or slide? [Rolls]

m) Does a duster roll or slide? [Slides]

n) Does a coin roll or slide or both roll and slide? [Both roll and slide]

o) Straight lines are of [3] types.

1) Standing line 2) Sleeping line 3) Slanting line.